Pets Bar Graph

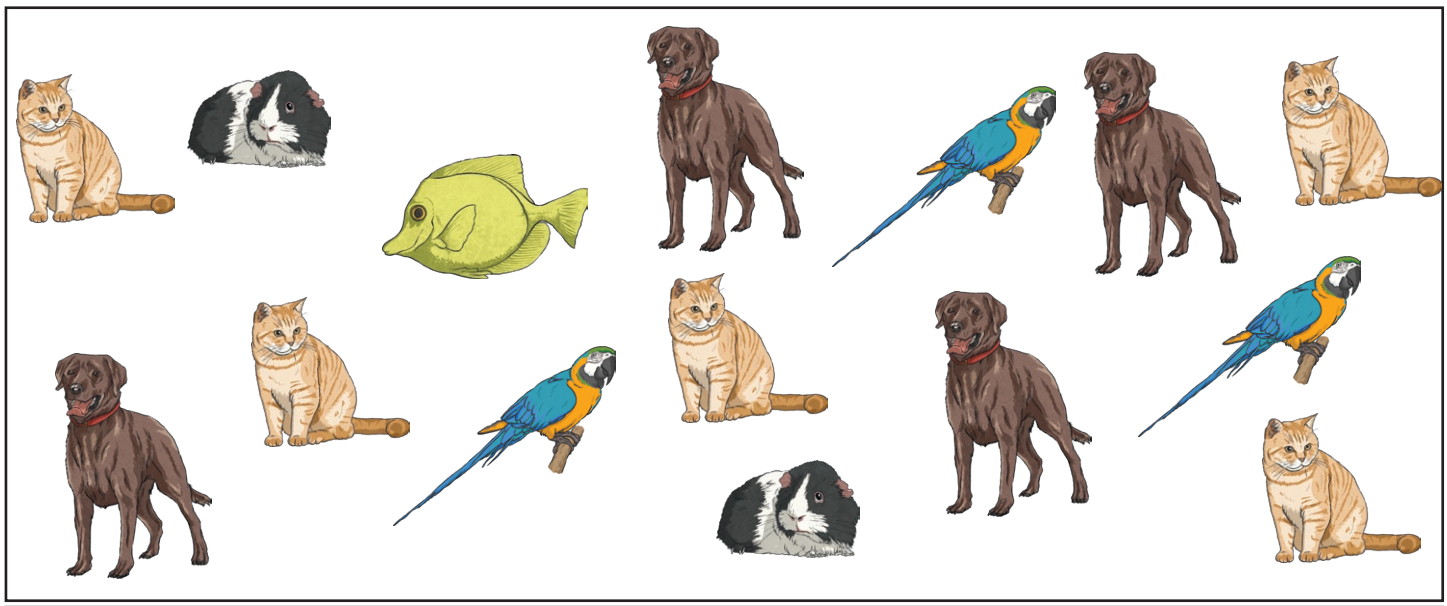

Some children were asked about their favourite pet. Complete the bar graph using the information below and then answer the questions about the graph.

5					
4					
3					
2					
1					
	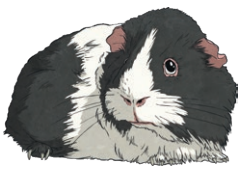	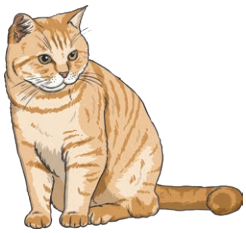	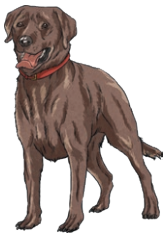	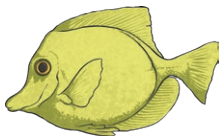	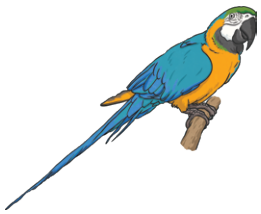

visit twinkl.com.au

Questions

1.

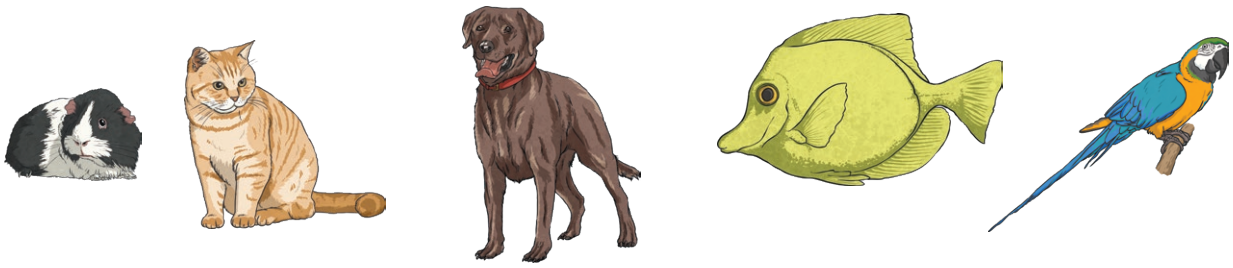

How many children took part in the survey?

2.

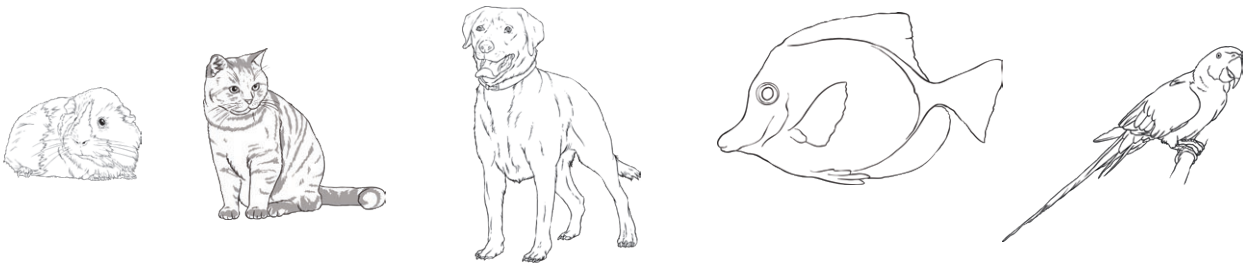

Which animal is the most popular? Colour the picture of the animal which occurred the most.

3.

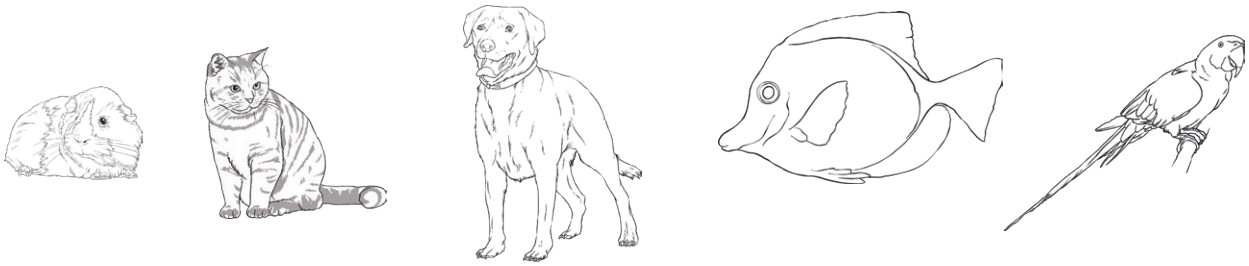

Which animal is the least popular? Colour the picture of the animal which occurred the least.

visit twinkl.com.au

Answers

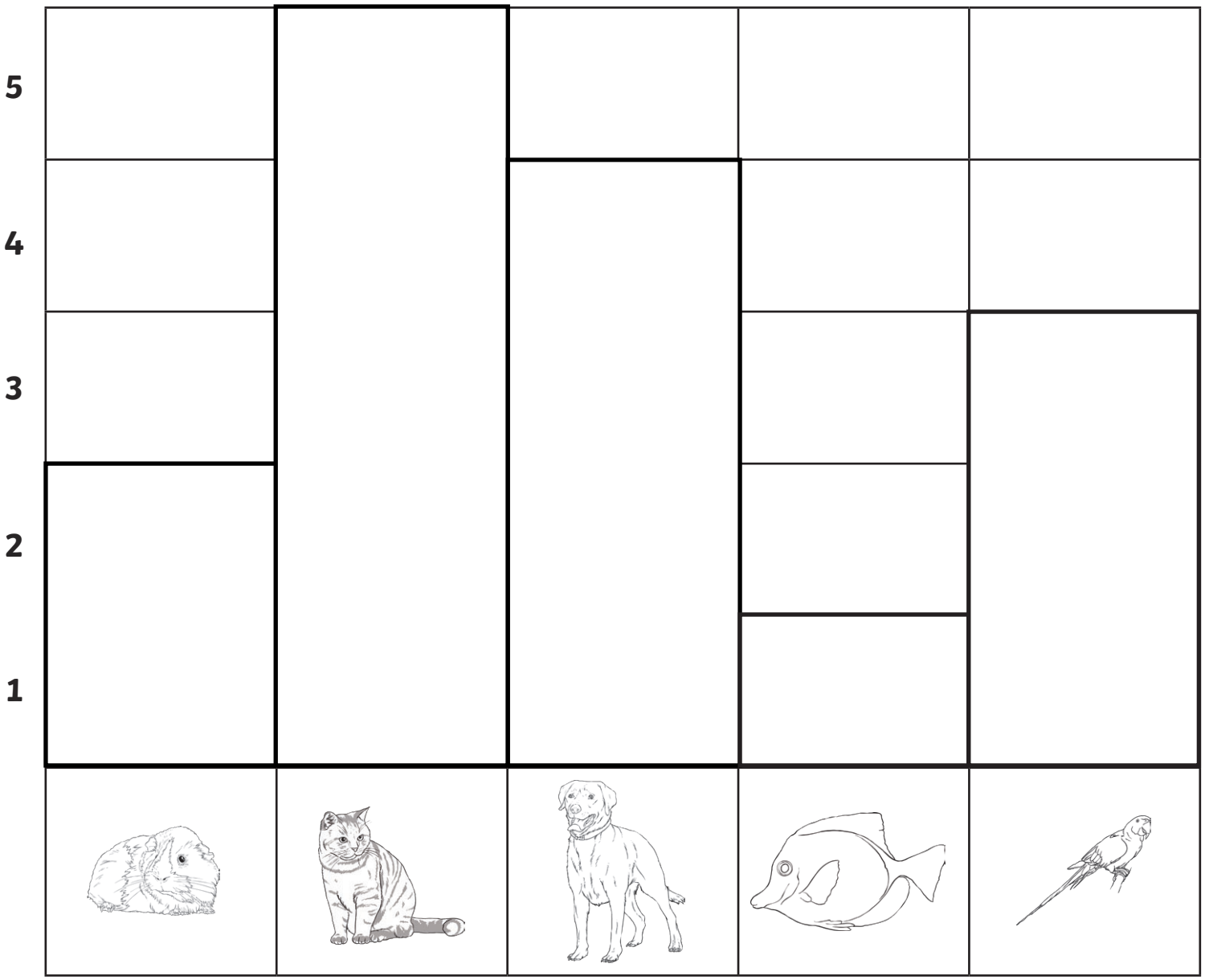

1. 15 children
2. Cat
3. Fish

Pets Bar Graph

Some children were asked about their favourite pet. Complete the bar graph using the information below and then answer the questions about the graph.

Pet	Tally
Dog	||||
Cat	~~||||~~
Bird	|||
Fish	|
Guinea Pig	||

5					
4					
3					
2					
1					
	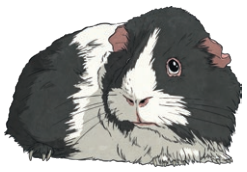	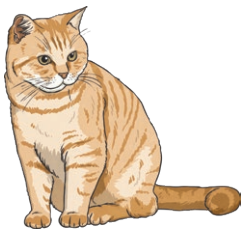	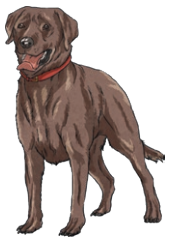	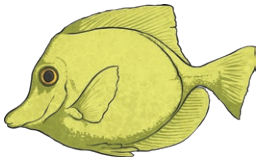	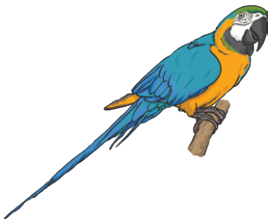

visit twinkl.com.au

Questions

1.

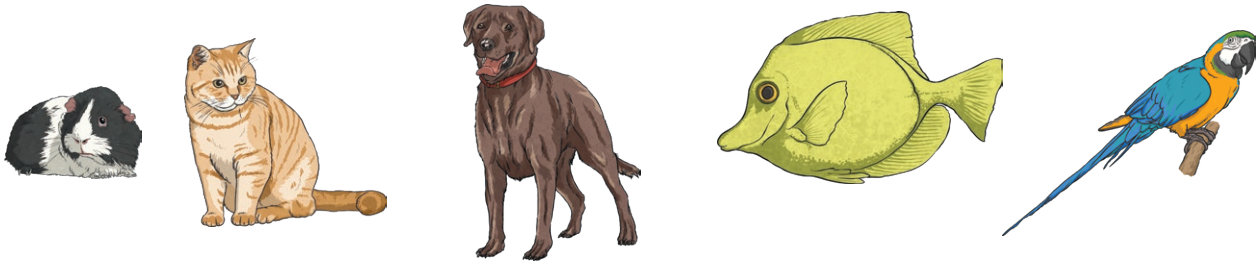

Which animal is the most popular? Circle the picture of the animal which occurred the most.

2.

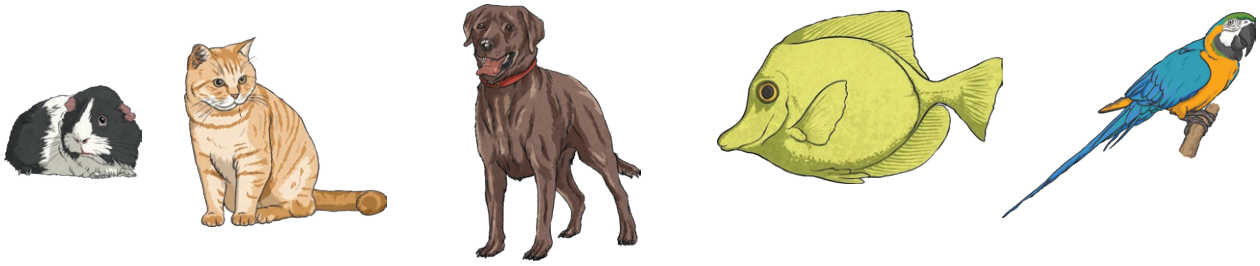

Which animal is the least popular? Circle the picture of the animal which occurred the least.

3. How many children took part in the survey? _____

4. How many children liked birds and cats? _____

5. How many children liked cats more than birds? _____

6. How many children liked dogs more than guinea pigs? _____

visit twinkl.com.au

Answers

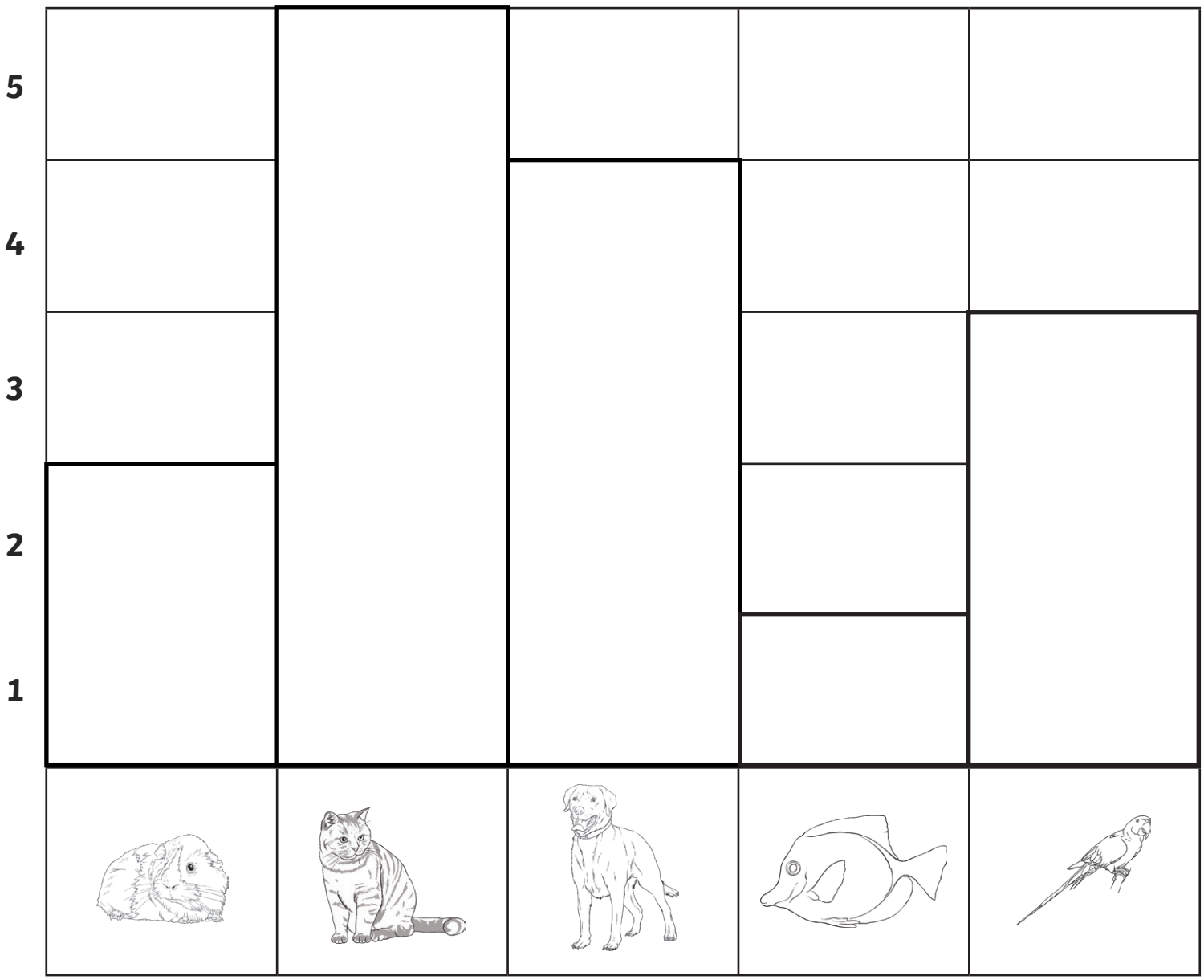

1. Cat
2. Fish
3. 15 Children
4. 9
5. 2
6. 2

Pets Bar Graph

Some children were asked about their favourite pet. Complete the bar graph using the information below and then answer the questions about the graph.

Pet	Tally
Dog	||||
Cat	~~||||~~
Bird	|||
Fish	|
Guinea Pig	||

5					
4					
3					
2					
1					
	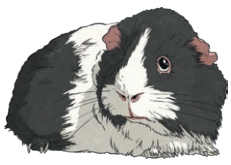	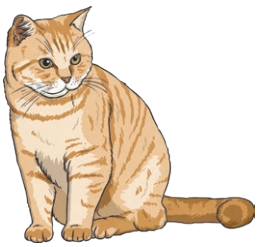	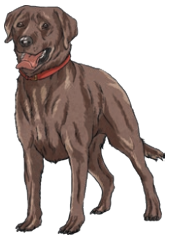	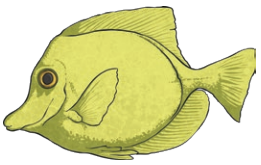	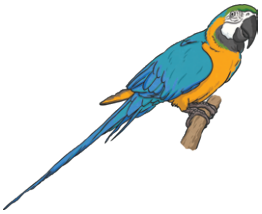

visit twinkl.com.au

Questions

1. How many children took part in the survey? _____

2. Which animal is the most popular? _____

3. Which animal is the least popular? _____

4. How many children liked cats more than birds? _____

5. How many children liked dogs more than guinea pigs? _____

6. Which animal did only one child like? _____

7. 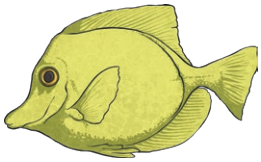 + 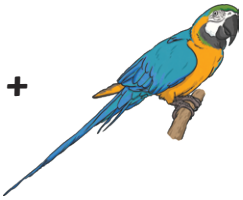 = _____

7. 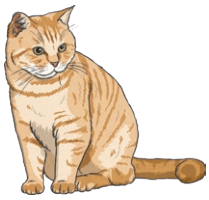 + 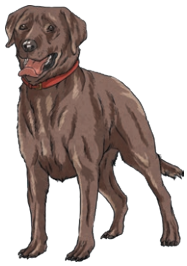 = _____

visit twinkl.com.au

Higher Ability

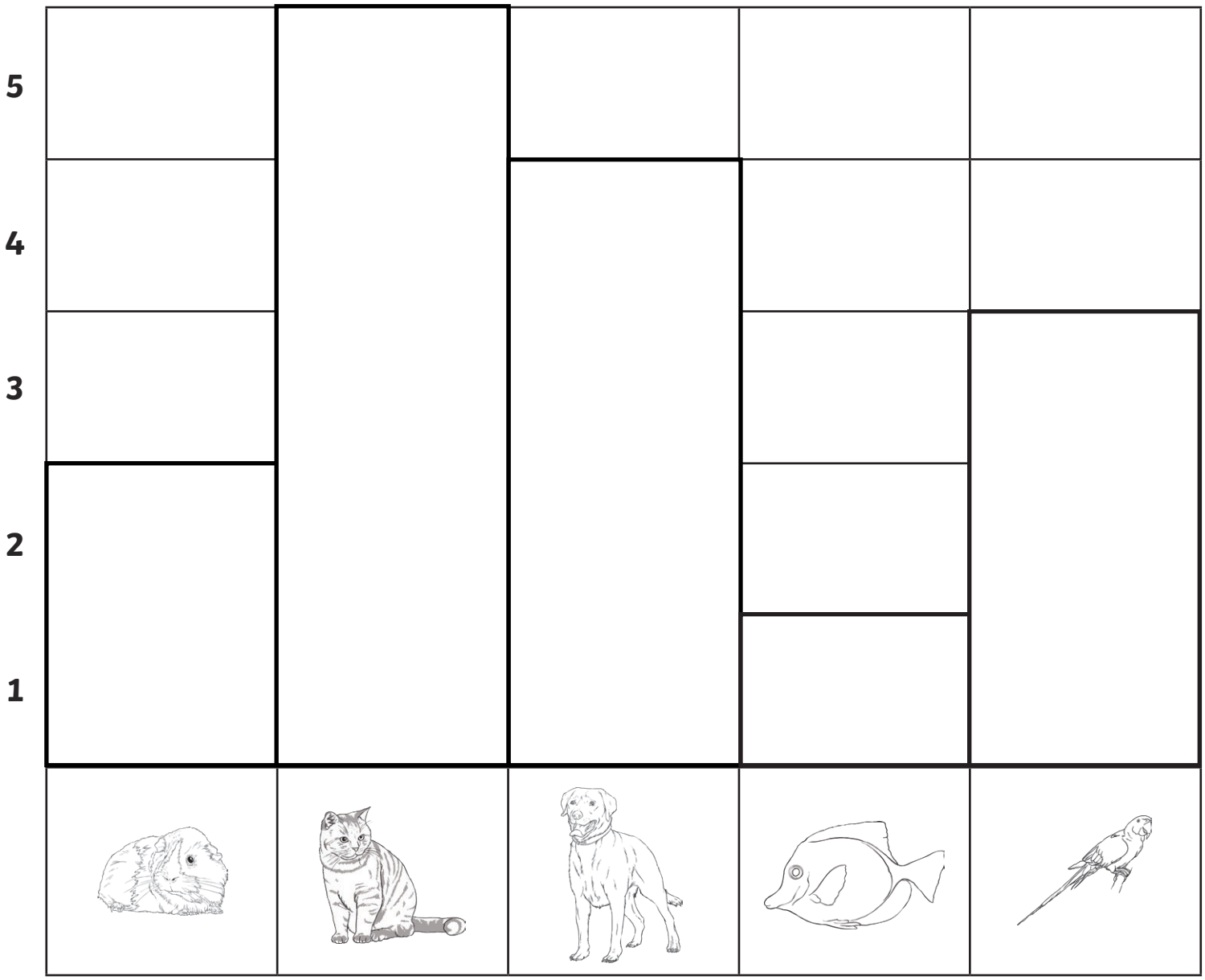

1. 15
2. Cat
3. Fish
4. 2
5. 2
6. Fish
7. 1 + 3 = 4
8. 5 + 4 = 9